Hwyl Mathemateg 3

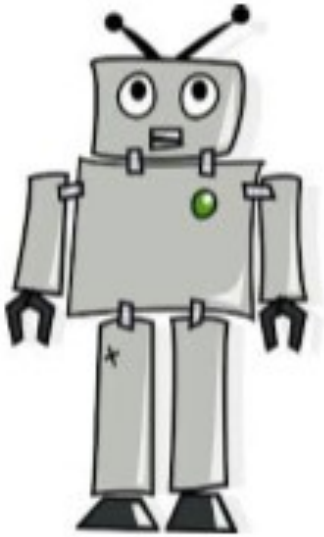

Maths Fun 3

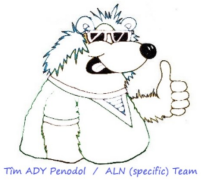

Tim ADY Penodol

Data

Helfa Trychfilod / Spot the Insects

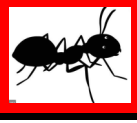	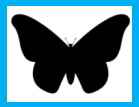	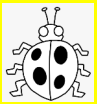	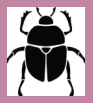	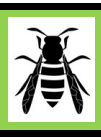	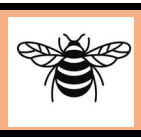

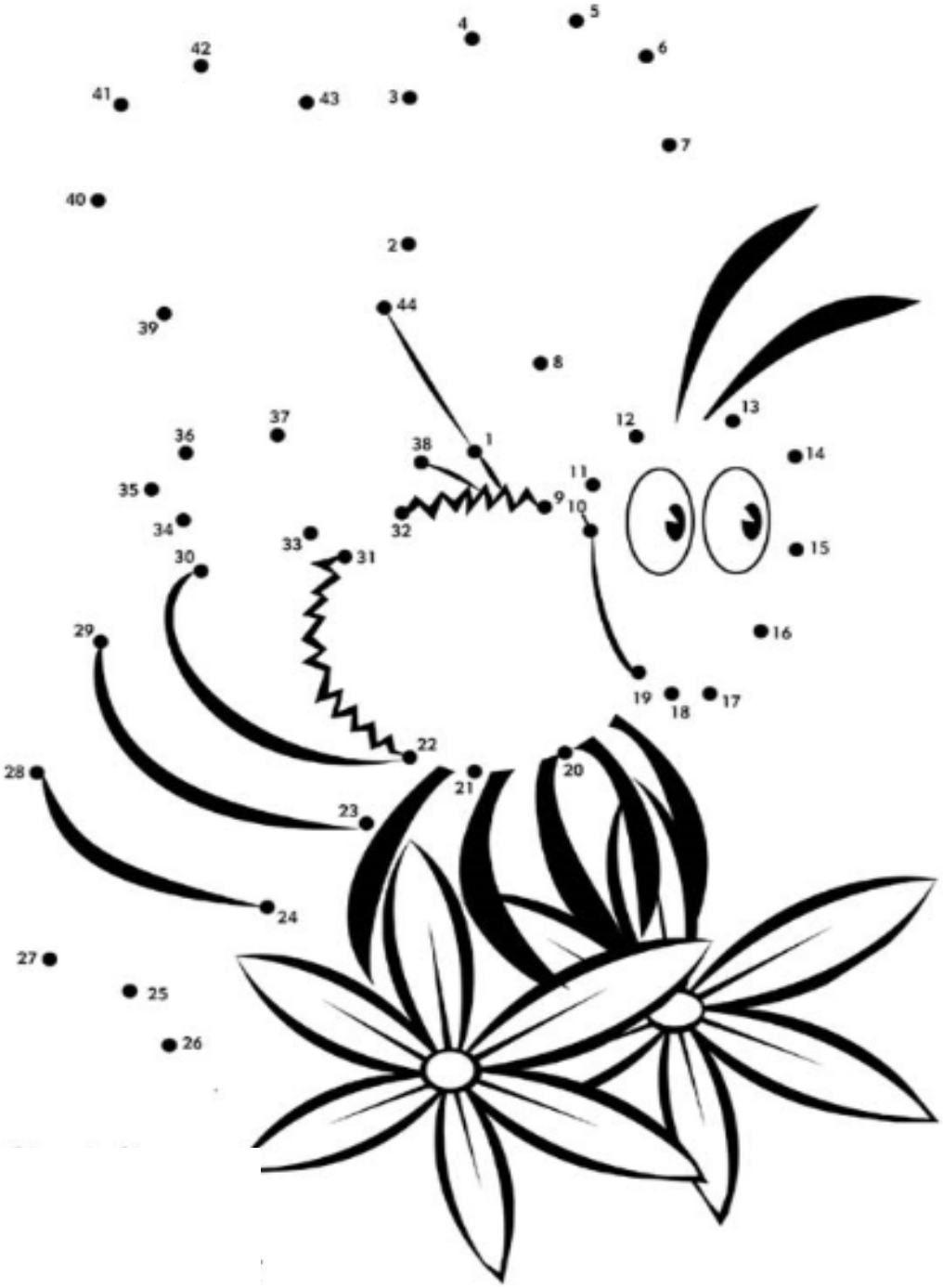

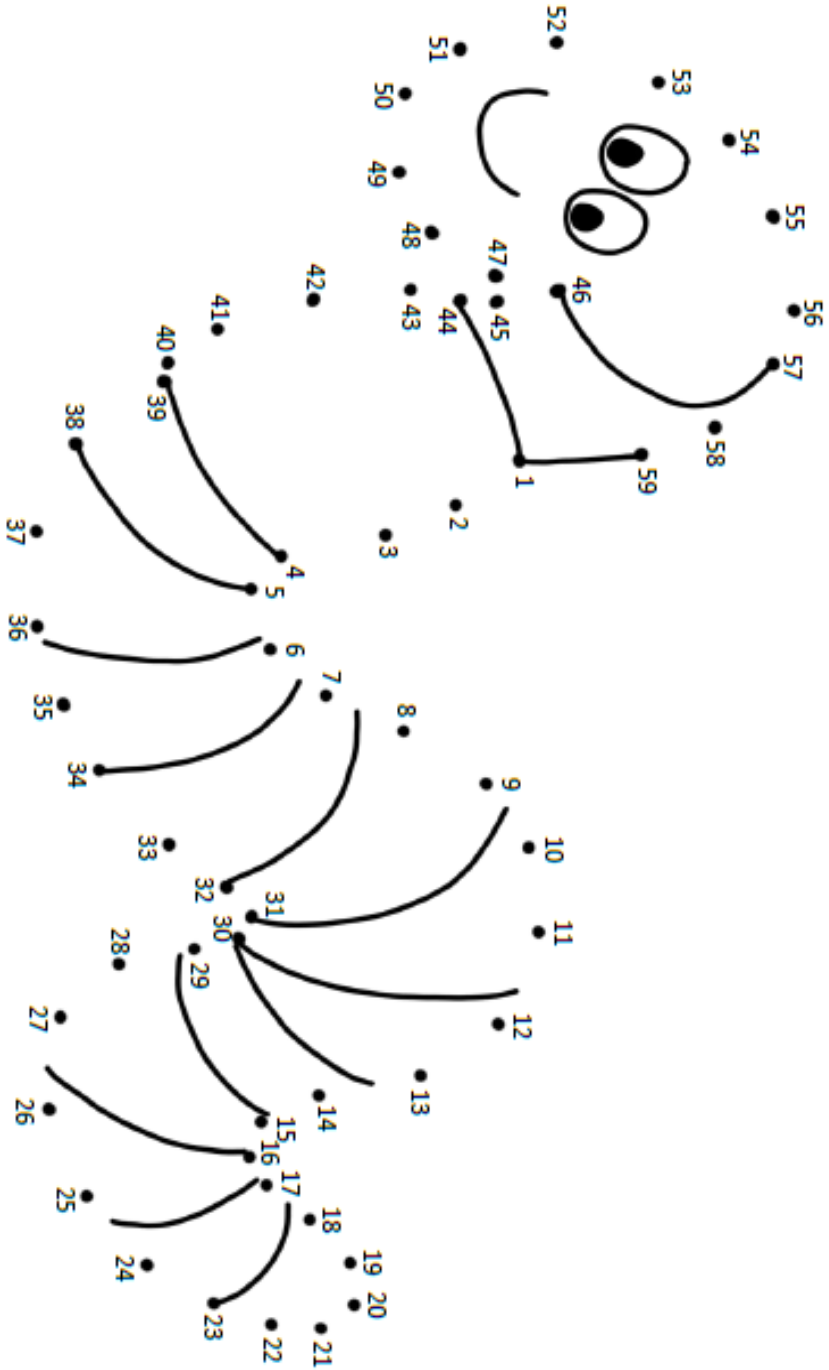

Treuliwch amser yn yr ardd / parc; efallai bydd angen graff mwy arnoch.

Beth am gymharu dyddiau'r wythnos?

Spend some time in your garden / park;

Perhaps you will need a bigger graph

How about comparing days of the we-ek?

Tim ADY Penodol

Faint mor hir fedrwch chi wneud y lindys? / How long can you make the caterpillar?

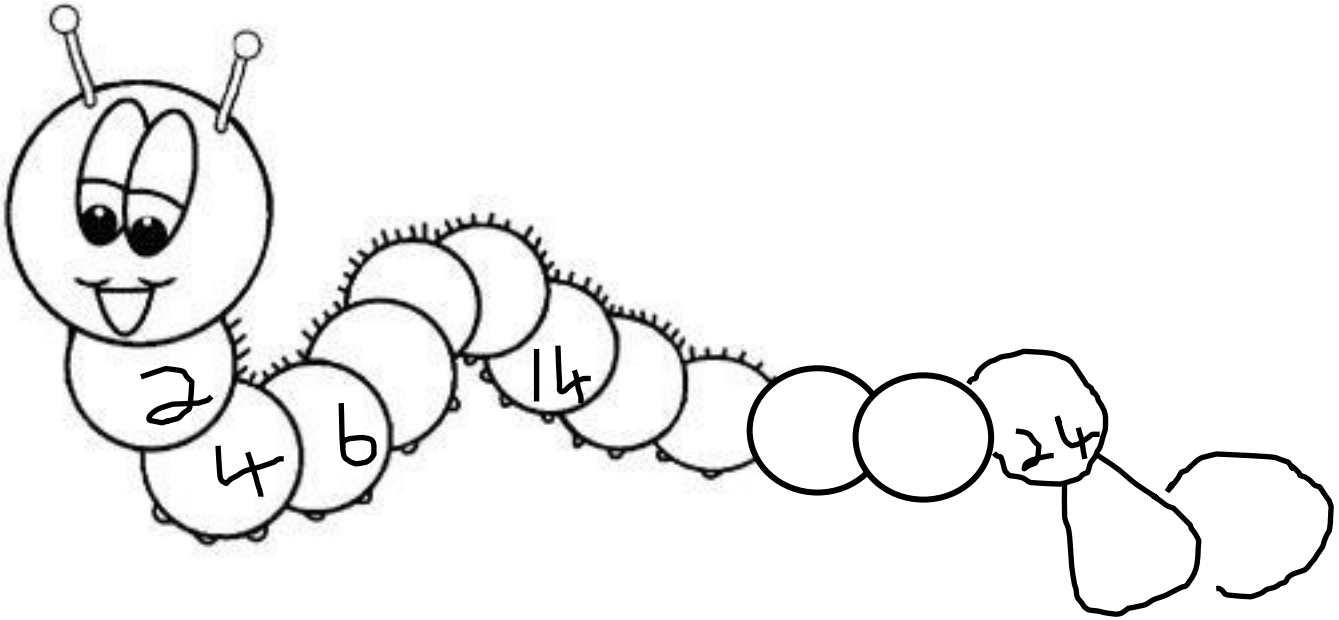

Cariwch ymlaen! / Carry on!

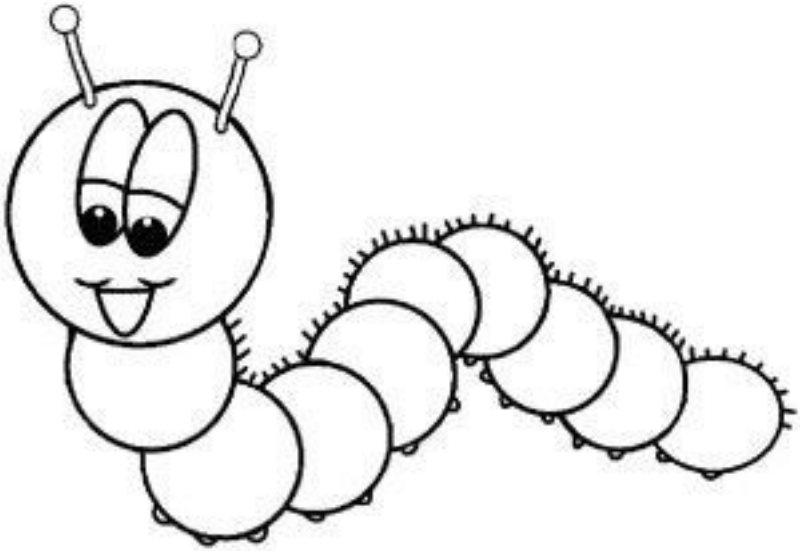

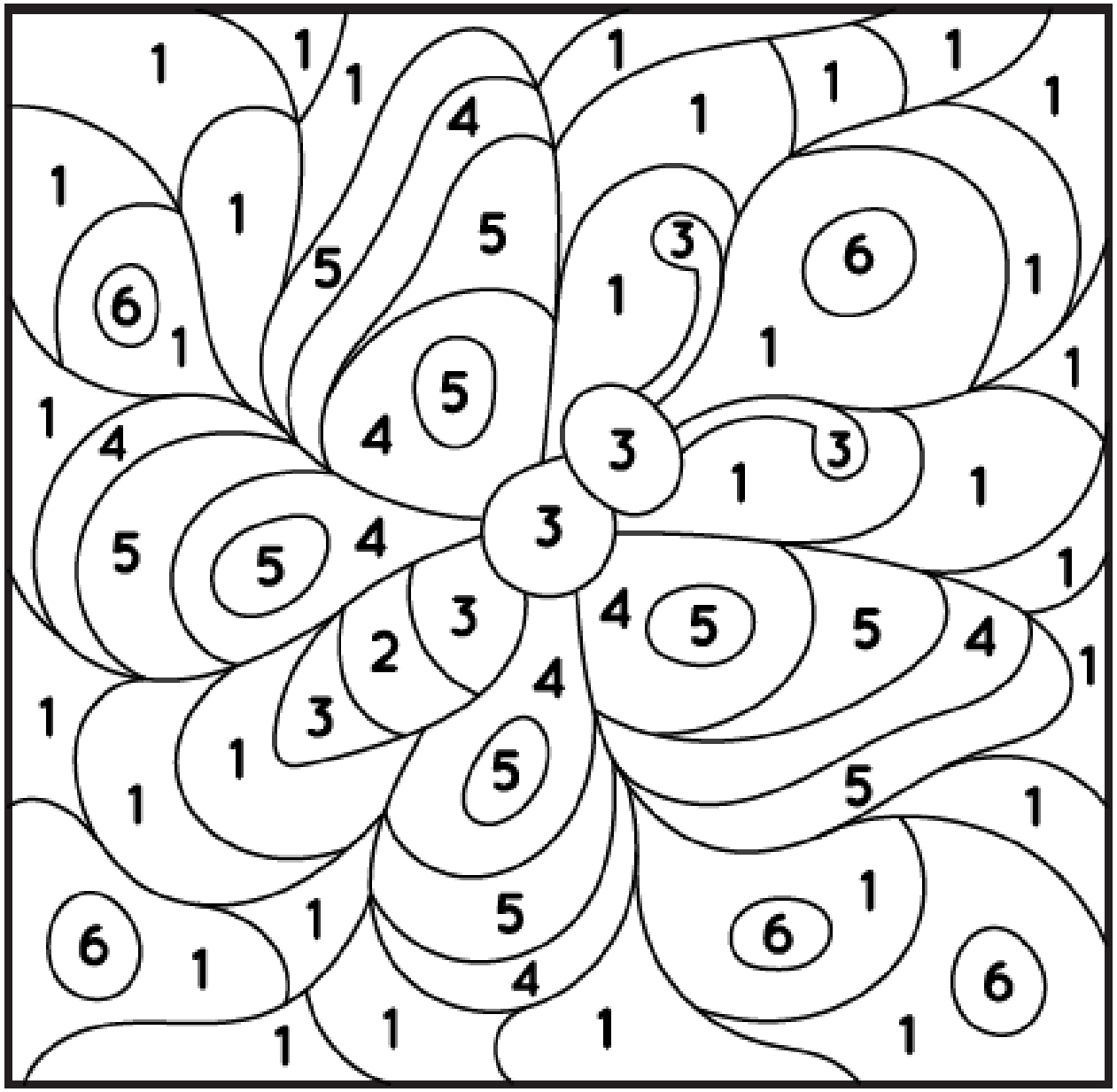

Beth am greu lindys eich hun a defnyddio tabl 3?

How about drawing your own caterpillar and use 3 X table?

1 - Green 2 - Orange 3 - Brown
4 - Blue 5 - Purple 6 - Yellow

1 Gwyrdd

2 Oren

3 Brown

4 Glas

5 Piws

6 Melyn

Tim ADY Penodol

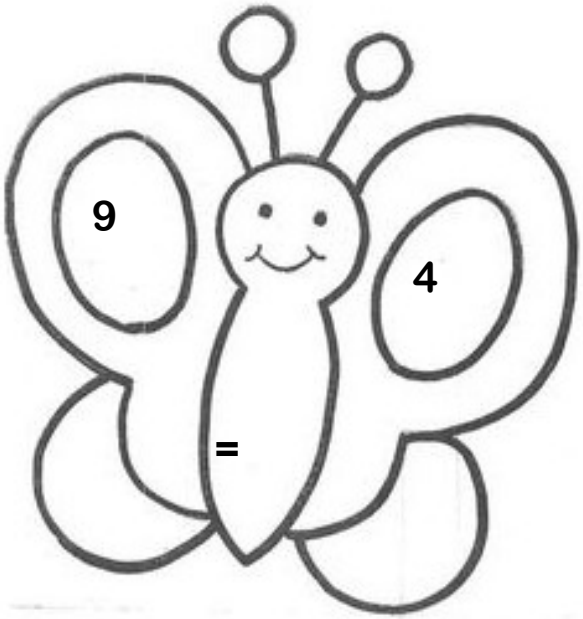

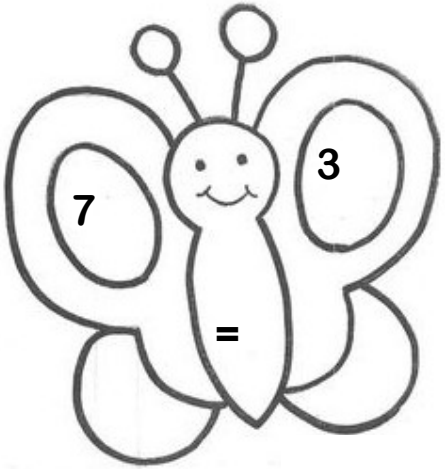

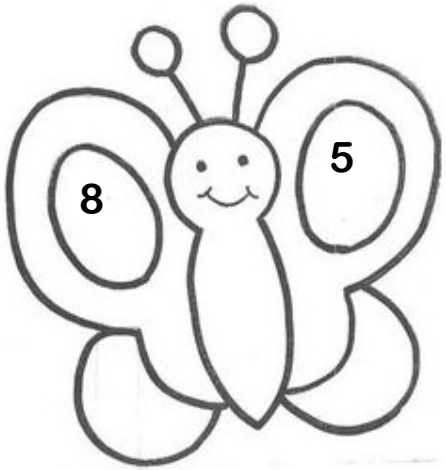

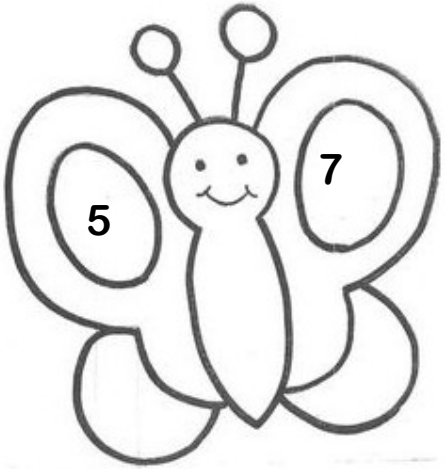

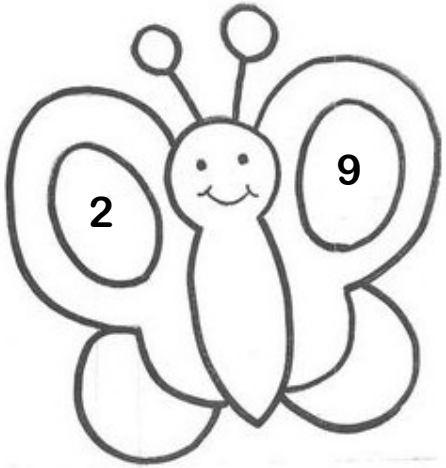

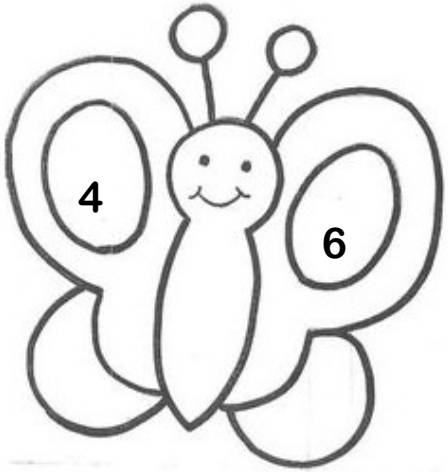

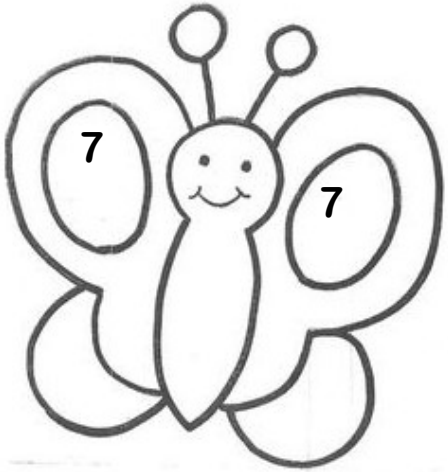

Adio : Atgoffwch eich plentyn i gychwyn efo'r rhif mwyaf a chyfri i fyny

Adding : Remind your child to begin with the largest number and count up

Beth am greu pili pala adio eich hun?

How about creating your own "adding butterflies"?

Tím ADY Penodol

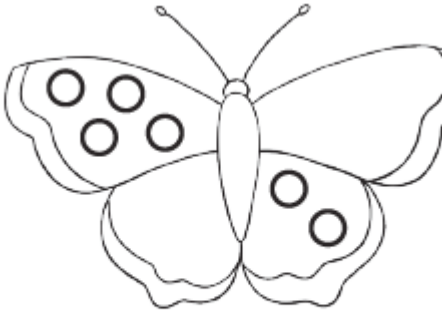

☐ + ☐ = ☐

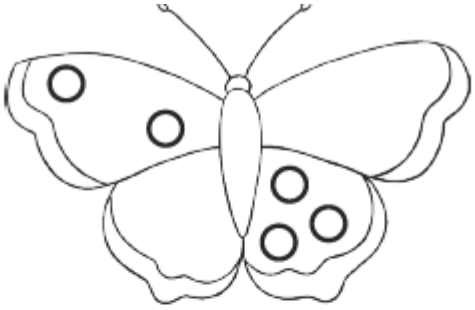

☐ + ☐ = ☐

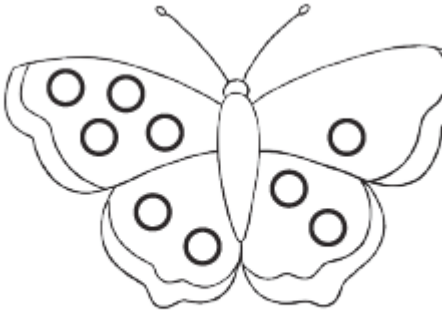

☐ + ☐ = ☐

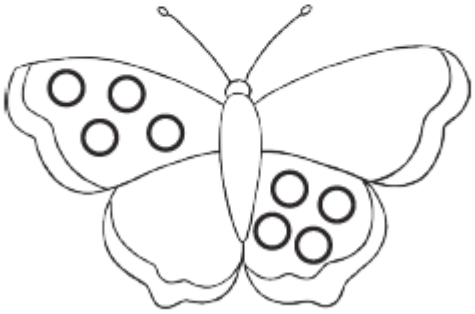

☐ + ☐ = ☐

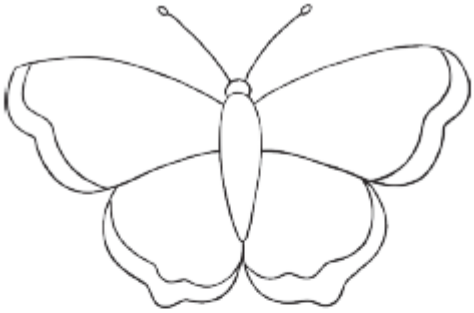

8 + 2 = 10

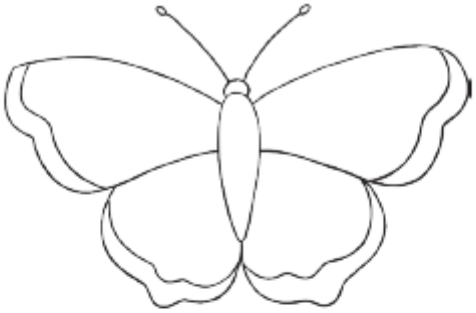

4 + 3 = 7

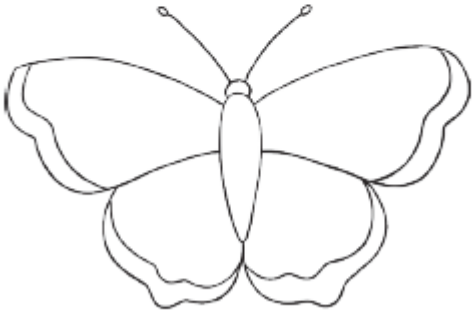

5 + 4 = 9

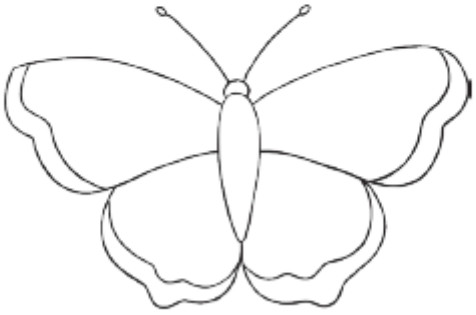

5 + 1 = 6

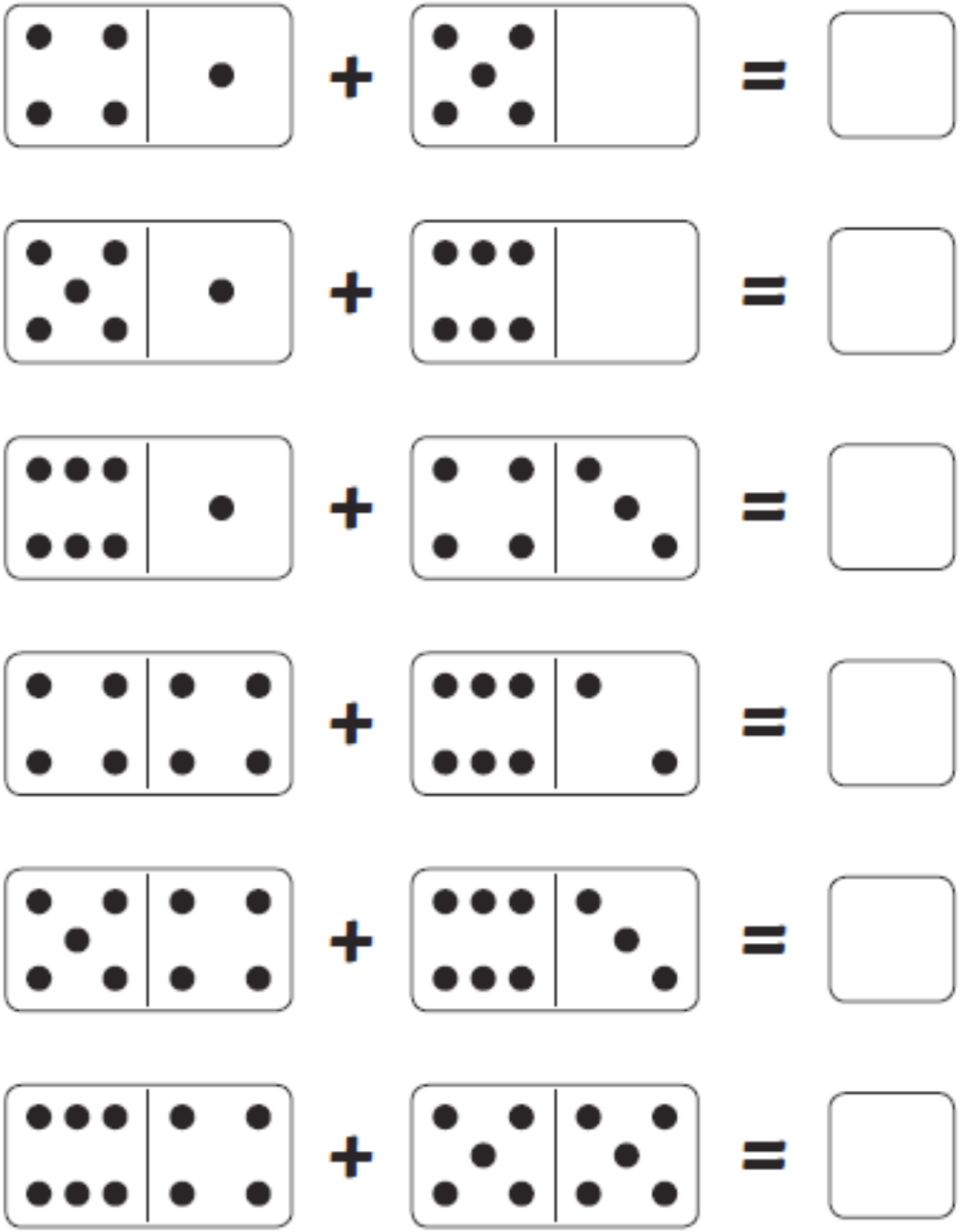

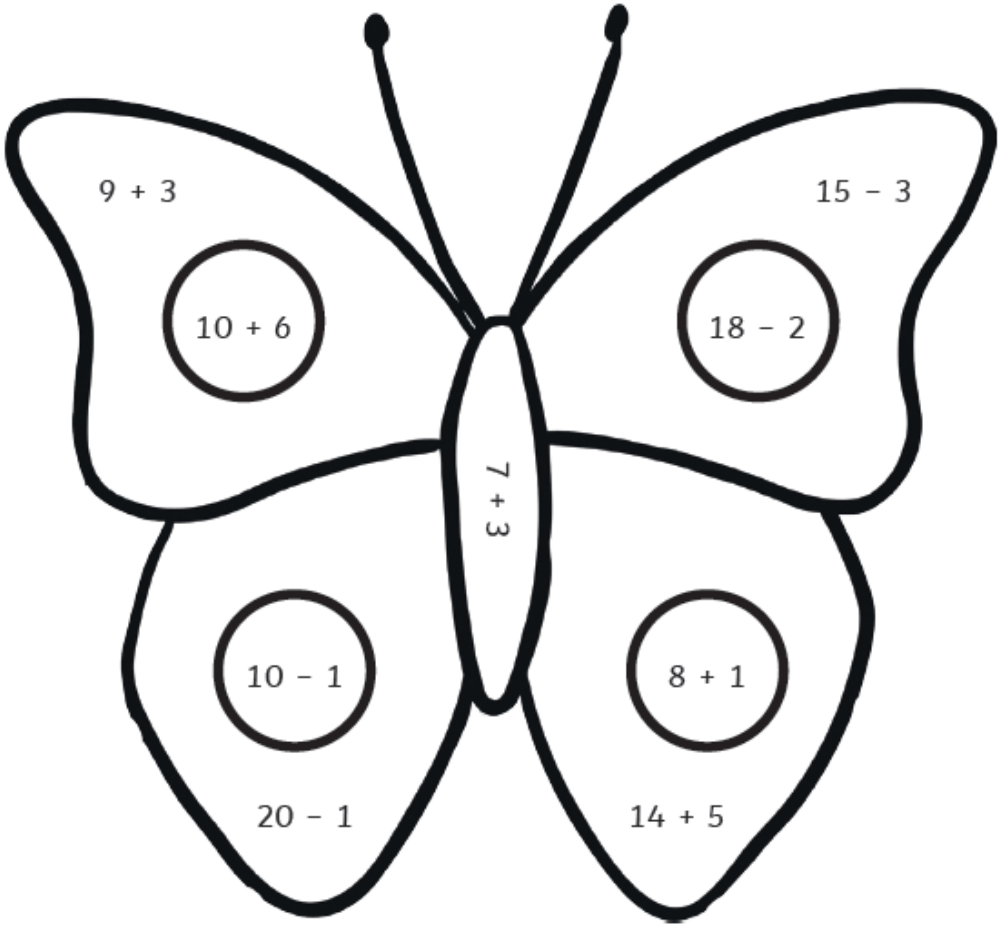

Tîm ADY Penodol

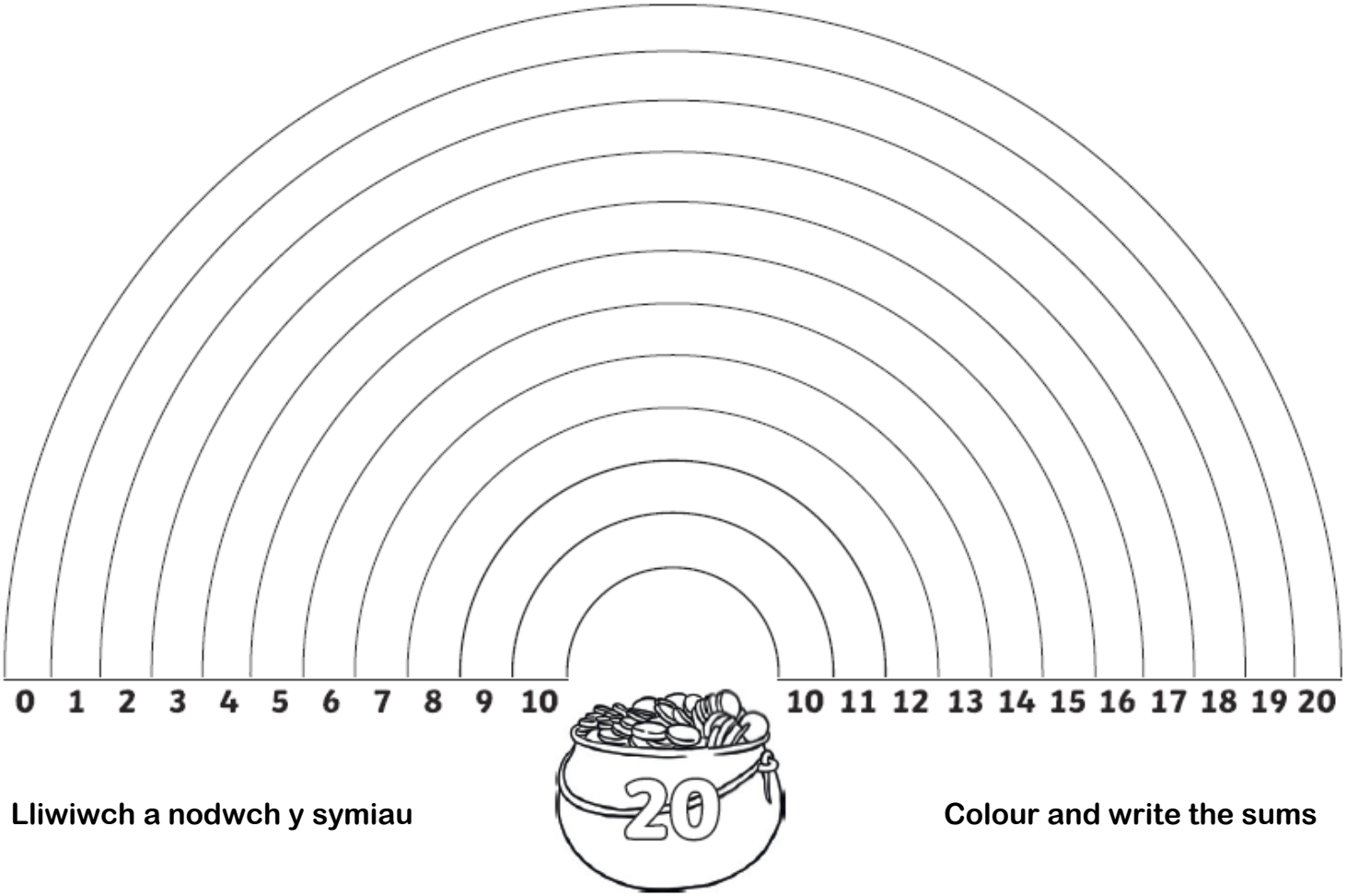

Lliwiwch a nodwch y symiau

Colour and write the sums

0 + 20 = 20

1 + 19 =

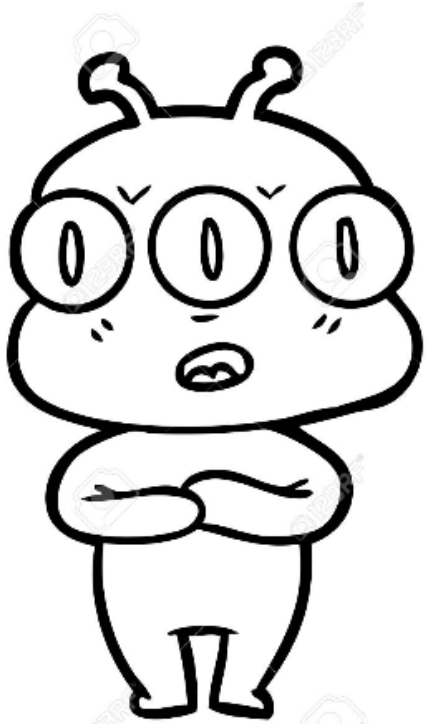

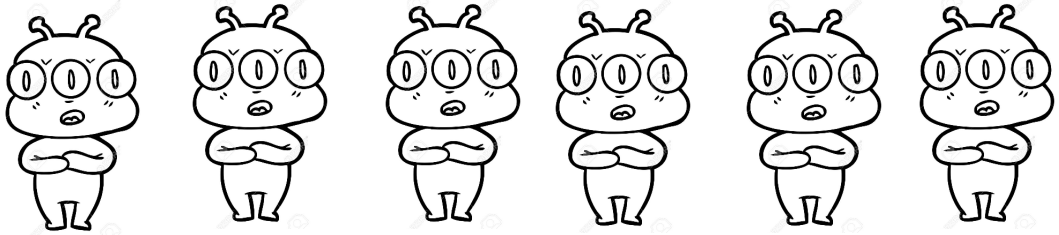

Dyma Bob. Mae gan Bob 3 llygad. Sawl llygad sydd gan 2 Bob?

This is Bob. Bod has 3 eyes. How man eyes would 2 Bobs have?

Sawl Bob? / How many Bobs?	Sawl llygad? How many eyes ?
1	3
2	6
3	
4	

1 x 3 = 3

2 x 3 = 6

3 x

0	3	6
9	12	15
18	21	24
27	30	33
36	39	42
45	48	51

Tîm ADY Penodol

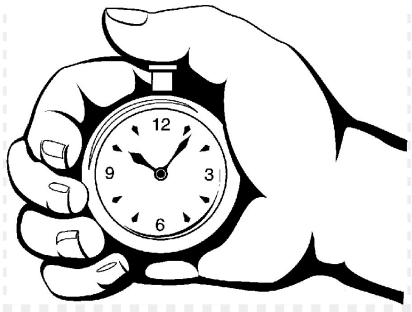

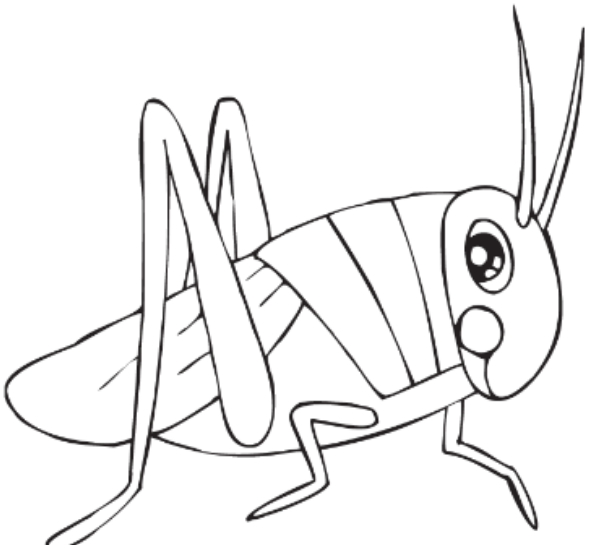

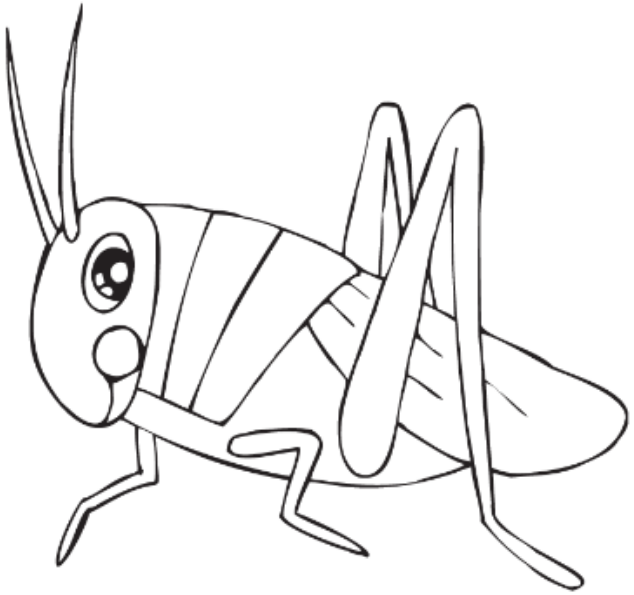

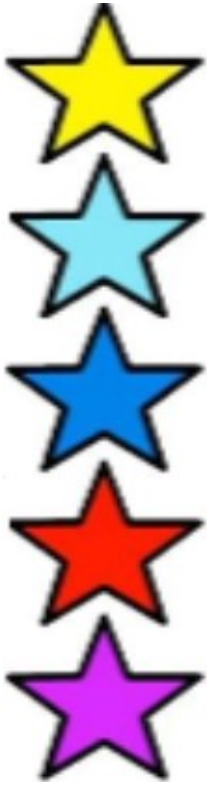

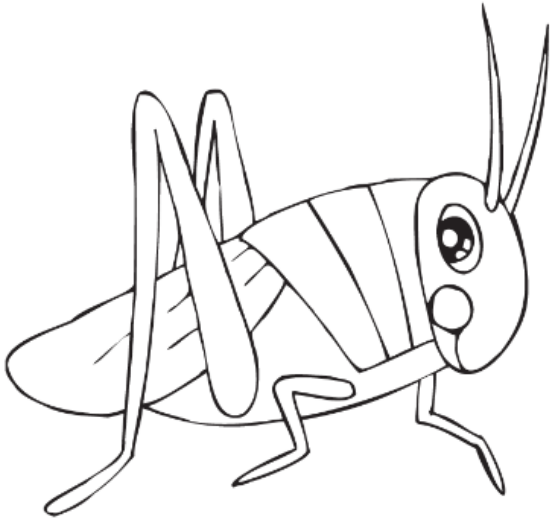

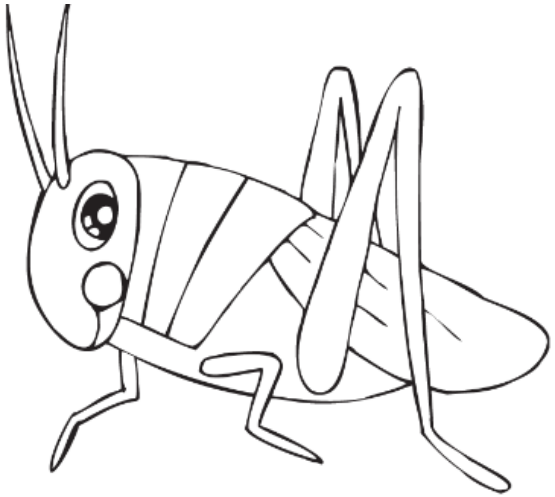

Torrwch y rhifau allan—faint mor sydyn fedrwch chi eu trefnu'n gywir? Fedri di guro amser dy hun?!

Cut out the numbers—how quickly can you place them in the correct order? Can you beat your personal best?!

Defnyddiwch pob lliw i liwio'r sioncyn y gwair yn wahanol bob tro

Use all of the colours to colour the grasshopper differently each time

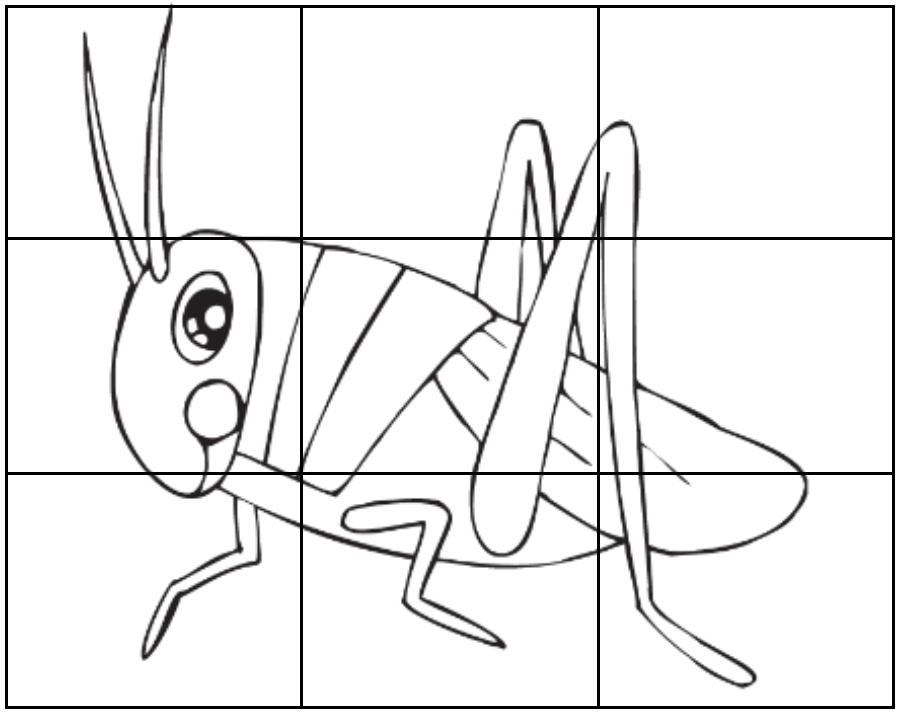

Tîm ADY Penodol

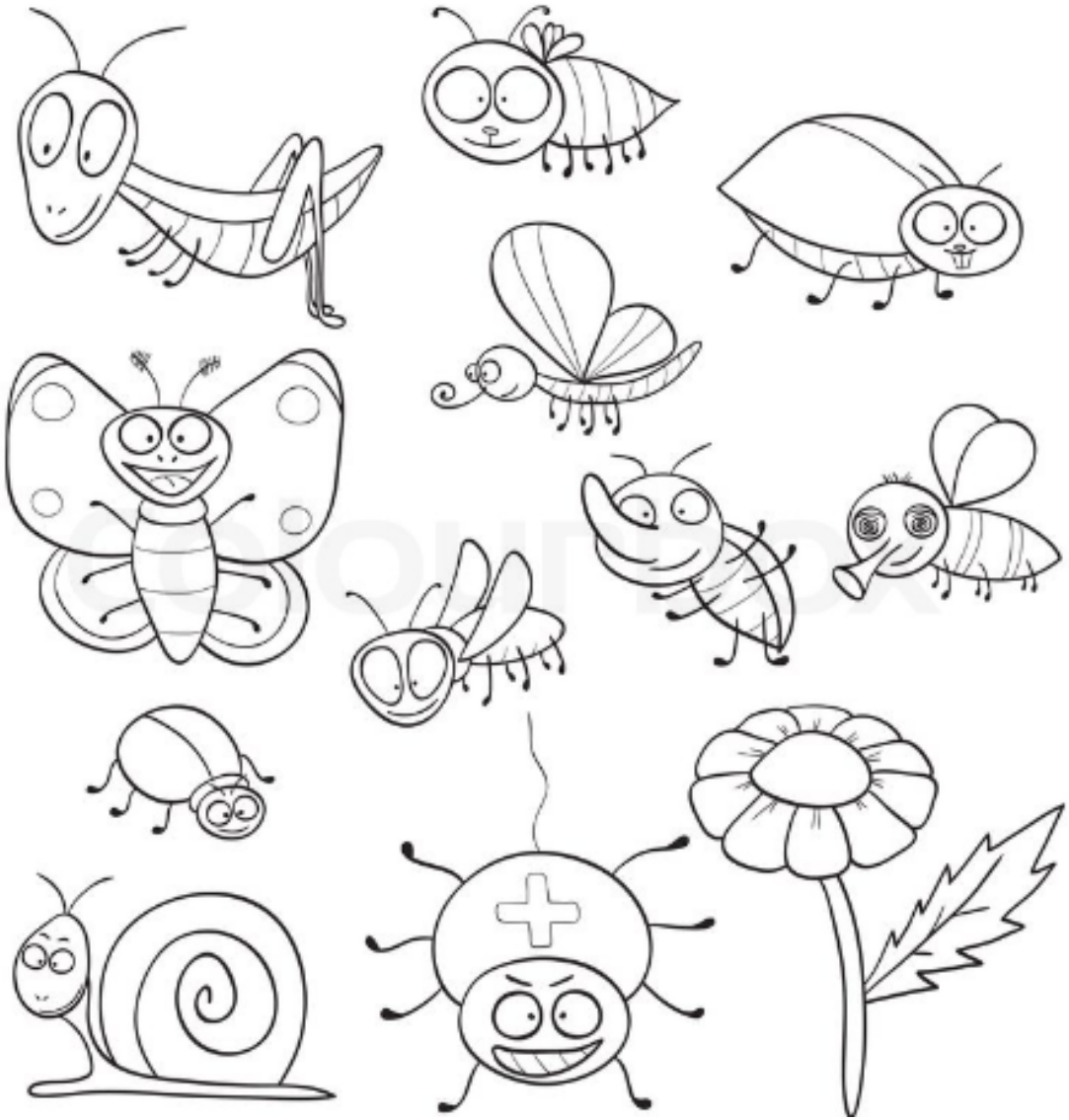

Cyfri

Sawl trychfil?	
Sawl trychfil efo adenydd?	
Sawl coes?	
Sawl trychfil heb goesau?	
Sawl trychfil sydd yn methu hedfan?	
Sawl trychfil gyda smotiau?	
Sawl trychfil gyda streipiau?	
Sawl blodyn?	
Sawl petal?	

Counting

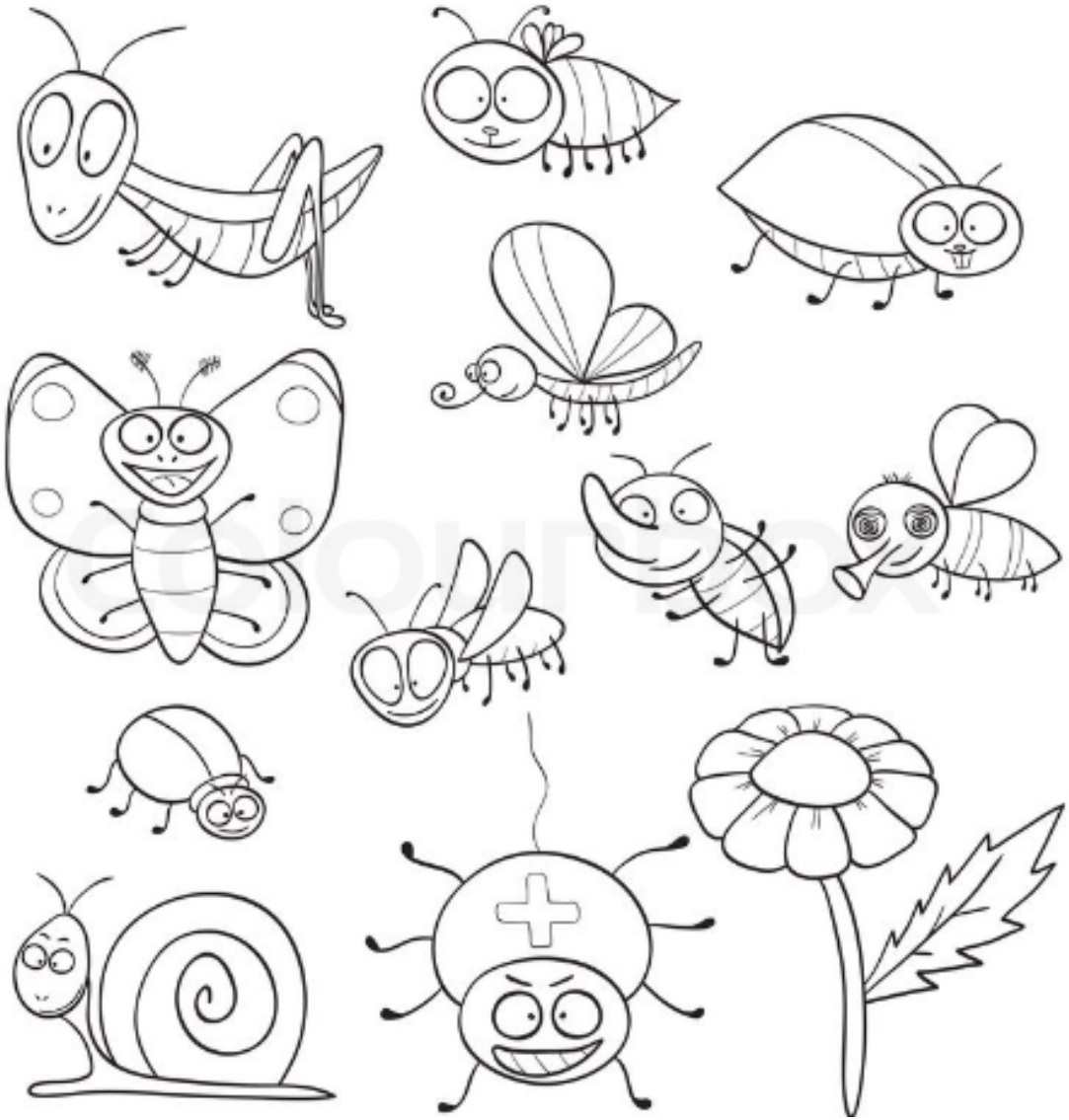

How many minibeasts?	
How many with wings?	
How many legs can you see?	
How many without legs?	
How many can't fly?	
How many with spots?	
How many with stripes?	
How many flowers?	
How many petals?	